

# Actividades de verano 2019

Nombre y apellidos:
Curso: Grupo:

2º Ed. Primaria
Natural Science

#### **MY SCHOOL**

Circle the senses they are using.

	sense
James is eating an ice cream.	80 W D
Sarah can hear her cat meowing.	80 W D
Alice is smelling some perfume.	80 W D
The baby is playing with a soft teddy.	80 W D
Rachel is reading a comic book.	80 W D

Match the activities to the places.

library

classroom

playground

play football
read a book



#### Classroom rules


In my class, there are some rules. Our teacher has pictures of the rules on the wall.

We stand in line outside the classroom before we start. We knock on the door if we arrive late. We do not shout in class and we listen to the teacher and our classmates. We put our hands up when we want to say something. We keep our classroom clean and tidy. We put rubbish in the bin. We have a special bin for paper and we recycle it.

stand in line shout and talk in class	listen to your classmates
Complete the table.	
My class	
What is the name of your teacher?	
How many people are there in your class?	
What is your favourite subject?	
What is your favourite game or sport?	

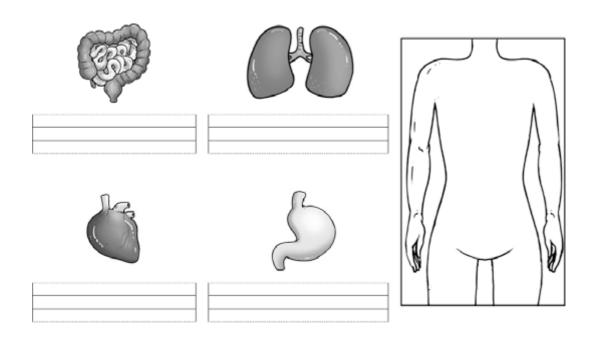
# **UNIT 1: THE HUMAN BODY**

Circle the joints and write the words. Match.



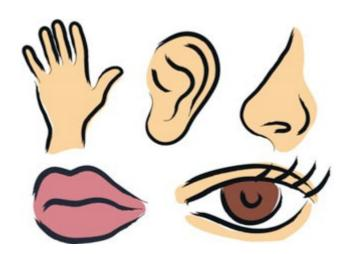
Shoulder Kne	e Hip	Wrist	Elbow	Ankle	
--------------	-------	-------	-------	-------	--

> Write the names of the organs and draw them in the correct place.



Which organ do we use for each sense? Write and match.

Ears	Skin	Eyes	Tongue	Nose



I can hear \	with	my
--------------	------	----

I can see with my

\_\_\_\_\_•

I can smell with my

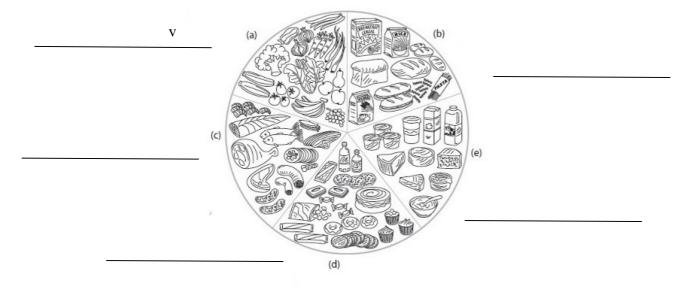
\_\_\_\_\_

I can touch with my

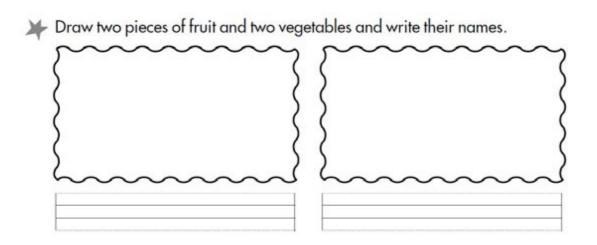
\_\_\_\_\_

# **UNIT 2: FOOD**

Write the food groups in the correct place.




Bread and	Fruit and	Meat and	Milk and	Sugary
cereals	vegetables	fish	dairy	foods



### **UNIT 3: ANIMALS**

Colour the viviparous animals.



Circle the mammals and cross out the oviparous animals.

*	Are	the	sentences	true	(T)	or	false	(F)\$
---	-----	-----	-----------	------	-----	----	-------	-------

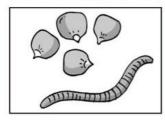
Eagles are viviparous animals.

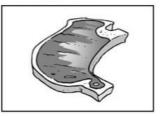
Oviparous animals are born from eggs.

Cows are mammals.


Oviparous animals drink their mothers' milk.


# Match the animals to the food they eat.

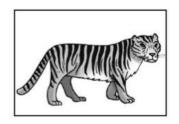













# **UNIT 4: MORE ANIMALS**

#### Colour the invertebrate animals.





#### A bird that cannot fly

An emu is a bird that lives in Australia. It is the largest bird in Australia. Emus can be 2 metres tall and weigh 60 kilograms.

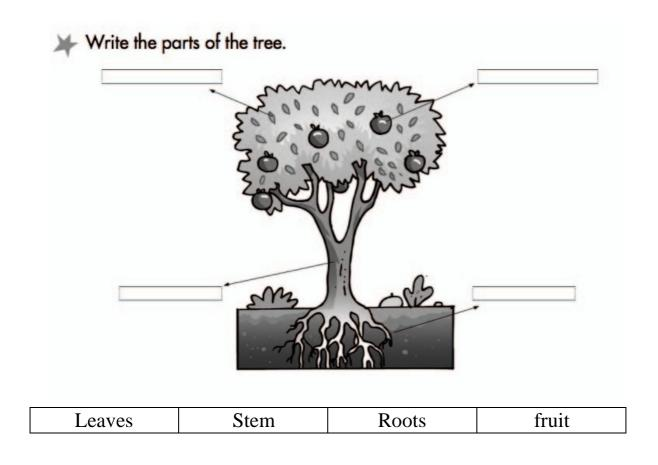
Emus cannot fly. They walk and run and they can swim too! Emus have feathers, long necks, sharp beaks, long legs and three toes.

They are omnivores. They eat plants and insects. Emus are oviparous animals. The baby birds are born from eggs. A baby emu is called a chick.



*	Answer the question	ns.		
	Where do emus live	ş		_
	How do emus move	, <b>?</b>		
	What do they look	like?		_
	What do emus eats			_
*	Circle the words relat	ed to birds.		
	feathers	fur	four feet	
	beaks	lungs	gills	

# **UNIT 5: PLANT LIFE**



Are the sentences true (T) or talse (F)?
Evergreen trees lose their leaves in autumn.
Grass is thick and hard.
Plants get air and sunlight through their leaves.
Stamens contain pollen.


Draw lines showing which plant part the picture is:

Roots






Stems





**Flowers** 





Seeds






Leaves




# UNIT 6: WATER, LAND AND AIR

## > Write saltwater or freshwater.

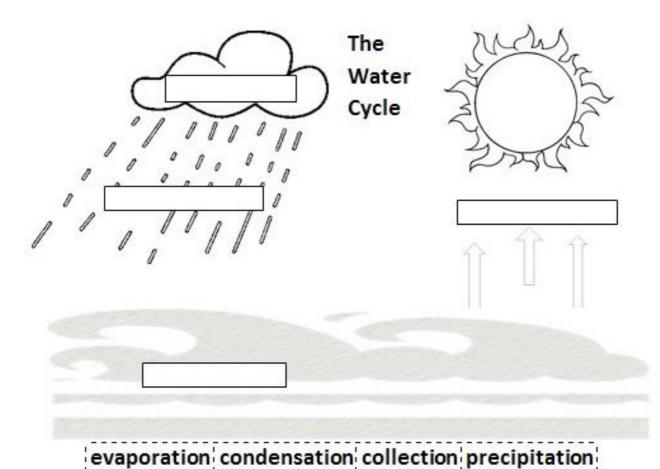


Water in oceans, lakes
and rivers is called
Water in caves and rocks is called
Be careful! Not all water is

 ➤ Colour the pictures and put the water cycle in order. Use numbers 1-4.



Label and colour the water cycle.



#### **UNIT 7: THE SUN**

Colour, label and match.


Moon	Sun	Earth
(Sings)		

Complete the sentences.

Rock	Eight	Gas				
The Sun is made of						
The Moon is made of						
There are	planets.					

Look at the pictures and complete the sentences with the words.

the Sun – 365 – 24 - its axis



# **UNIT 8: THE CITY**

#### Match the names.



















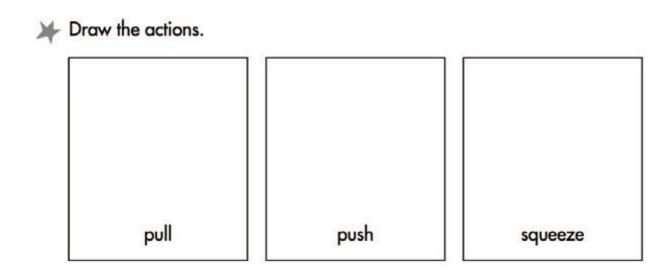


MUSEUM	THEATRE	SCHOOL	BANK	CINEMA
CHURCH	HOSPITAL	FACTORY	RESTAURANT	POLICE
				STATION

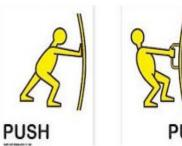
# **UNIT 9: MATERIALS**

		are	fill in the made	e gaps.	_ becaus	e	
are made ofbecause bricks are							
DHO	CKS are						
HOUS	SES	(	GLASS		RIGID		]
WINE	oows	1	TRANSP.	ARENT	BRICKS		
	Plastic	Wool		r Bricks	ı	1 1	paper
1	Natu	ıral		Ma	nufactu	red	$\dashv$
A nat	ural m	aterial	is made	by <b>peo</b>	ple /na	ture.	
	nufactu ole/na		aterial i	s made k	у		

# **UNIT 10: FORCES**



\* Identify the action and write it down.














# Some sounds give us information and some give us warning.

Complete the sentences.



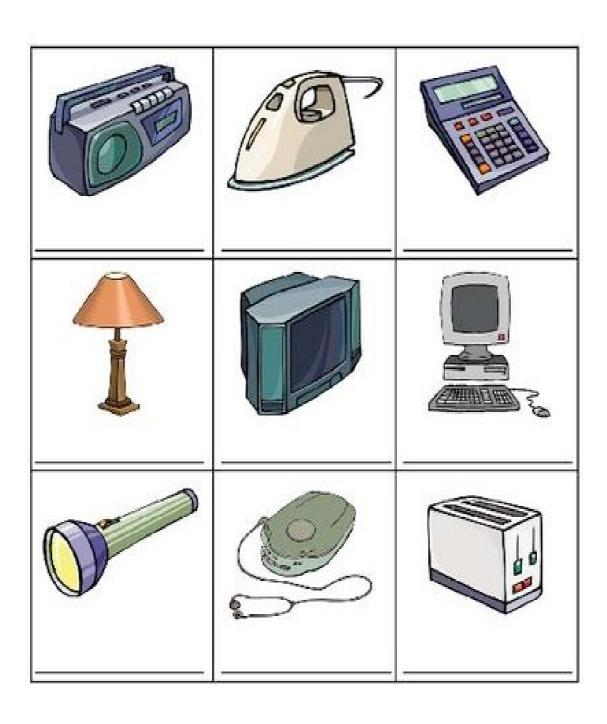
\_\_\_\_\_ give us warning.

\_\_\_\_\_ give us information.

# **UNIT 11: ELECRICITY**

# Mains Electricity or Batteries

Not all the things below are powered by mains electricity. Some are powered by batteries. Label each picture with 'mains' or 'batteries'.



Label the different parts of a computer.

